Graphic Communication

National 4/5 Homework Due Date:___/___/___

BUILDING DRAWINGS - LINE TYPES AND DRAWING SYMBOLS

Name the following drawing line types and symbols.

Line Type		Answer	
	A	_____	0 1
	B	_____	0 1
	C	_____	0 1
	D	_____	0 1
	E	_____	0 1
	F	_____	0 1
	G	_____	0 1

Drawing Symbols

_____	0 1	_____	0 1
_____	0 1	_____	0 1
_____	0 1	_____	0 1
_____	0 1	_____	0 1

Name: